**Determine what the value of A means in each problem.**

**1)**

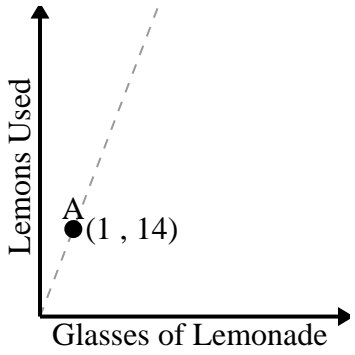


**2)**

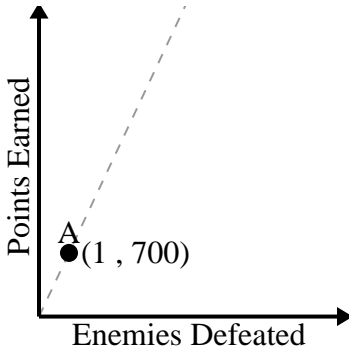


**3)**

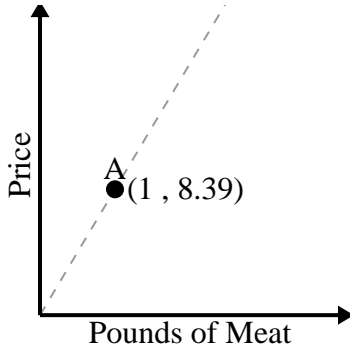


**4)**

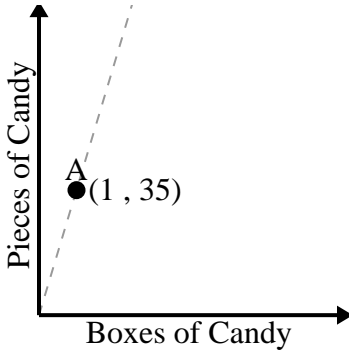


**5)**

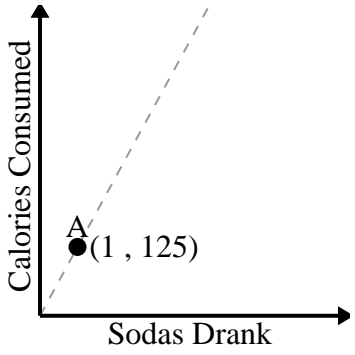


**6)**

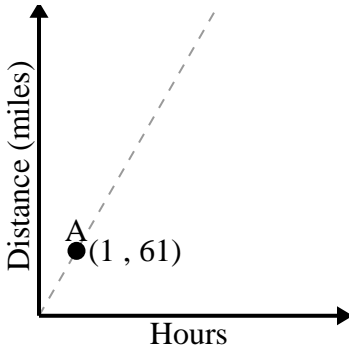




| 1-6 | 83 | 67 | 50 | 33 | 17 | 0 |
|---|---|---|---|---|---|---|

**Determine what the value of A means in each problem.**

**1)**

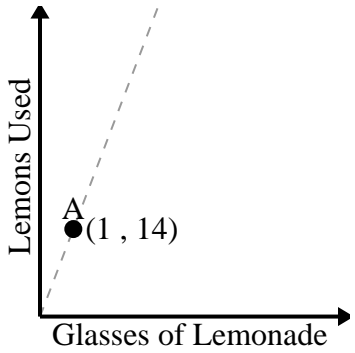


Every glass of lemonade requires 14 lemons.

**2)**

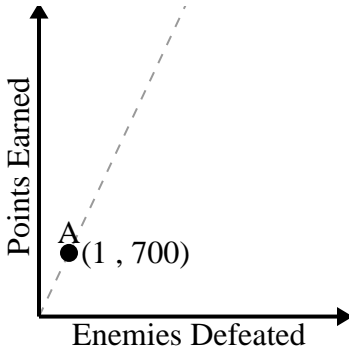


For every enemy defeated 700 points are earned.

**3)**

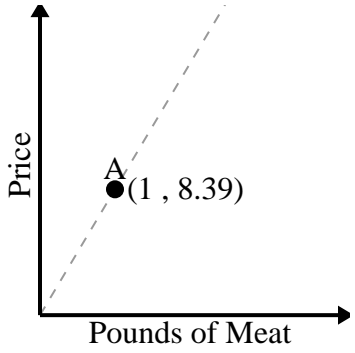


Every pound of meat costs $8.39.

**4)**

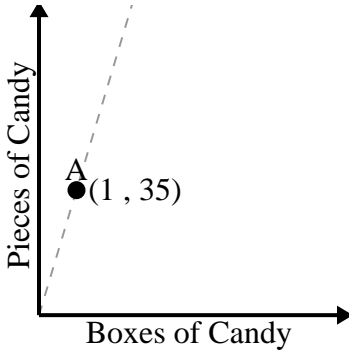


Every box of candy has 35 pieces of candy.

**5)**

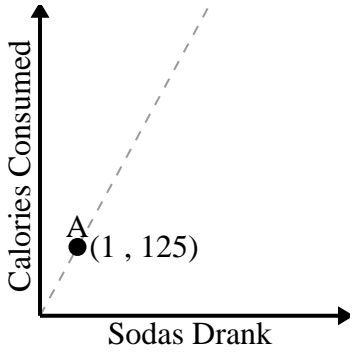


For every soda drank 125 calories are consumed.

**6)**

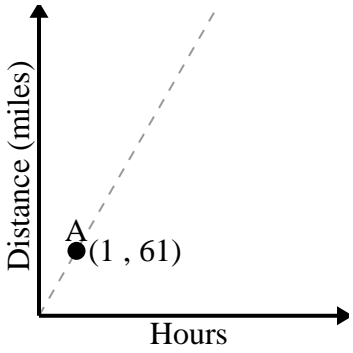


Every hour 61 miles are travelled.



| 1-6 | 83 | 67 | 50 | 33 | 17 | 0 |
|---|---|---|---|---|---|---|